Draw Pictograms (1-1)

7a. Maisy was drawing a pictogram to show the favourite colours in Year 2.

Class 2a	
Blue	𝍸 IIII
Green	𝍸 𝍸 II
Red	𝍸

Class 2b	
Red	𝍸 II
Blue	𝍸 I
Yellow	𝍸 III

Use Maisy's information to draw one vertical pictogram to show both sets of information.

GD

PS

Draw Pictograms (1-1)

7b. Jordan was drawing a pictogram to show the favourite pets in Year 2.

Class 2a	
Dog	𝍸 𝍸 III
Cat	𝍸 𝍸 𝍸
Bird	𝍸 I

Class 2b	
Cat	𝍸 𝍸 II
Bird	𝍸 III
Snake	IIII

Use Jordan's information to draw one vertical pictogram to show both sets of information.

GD

PS

8a.

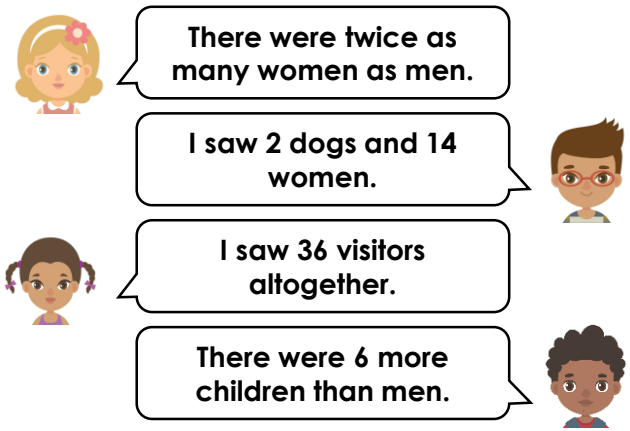

A class collected information about visitors to their school.

Use the statements to draw a pictogram.

GD

PS

8b.

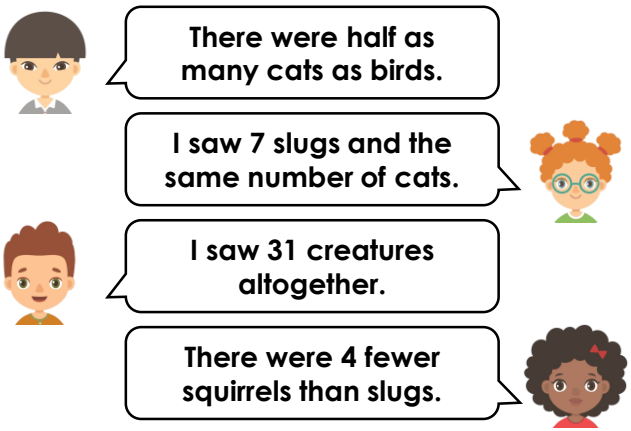

A class collected information about creatures they saw on the way to school.

Use the statements to draw a pictogram.

GD

PS

9a.

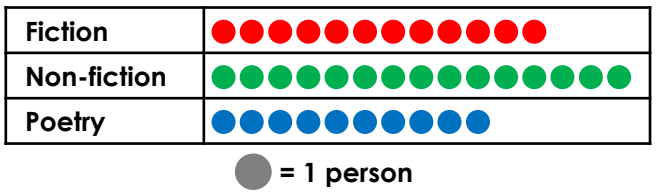

Find and correct the mistakes in Mandip's pictogram.

Fiction	𝍸 𝍸 II
Poetry	𝍸 𝍸 I
Comic	𝍸 III

Non-fiction	𝍸 𝍸 I
Poetry	𝍸 𝍸 𝍸
Fiction	𝍸 IIII

Explain what Mandip did wrong.

GD

R

9b.

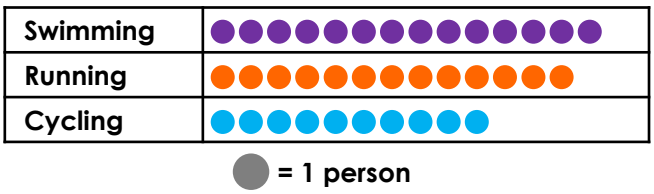

Find and correct the mistakes in Jakub's pictogram.

Running	𝍸 𝍸 𝍸
Cycling	𝍸 I
Swimming	𝍸 II

Cycling	𝍸 𝍸 I
Skipping	𝍸 𝍸
Swimming	𝍸 IIII

Explain what Jakub did wrong.

GD

R

CLASSROOM Secrets
© Classroom Secrets Limited 2018