Ladybird Doubles

Write the number sentence for each ladybird double.

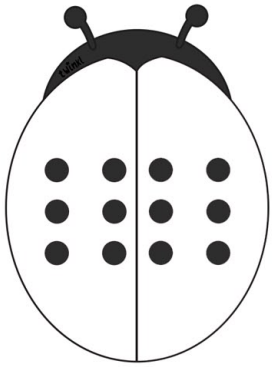

Double 6 is __

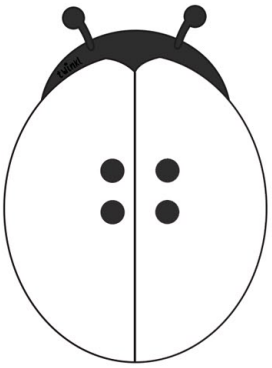

Double 2 is __

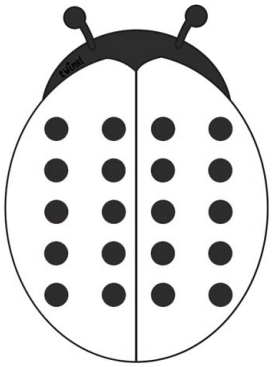

Double 10 is __

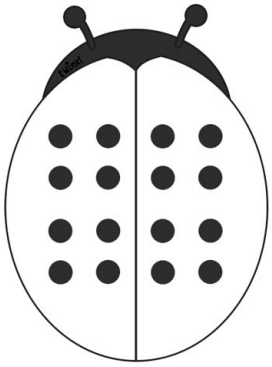

Double 8 is __

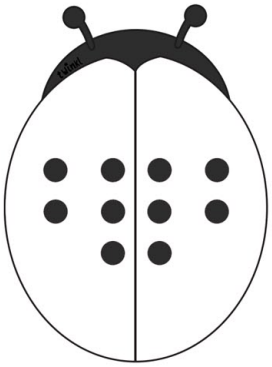

Double 5 is __

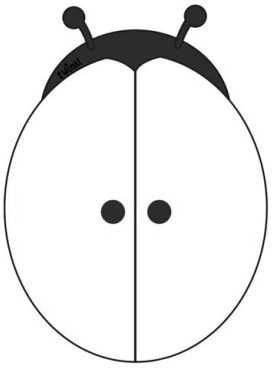

Double 1 is __

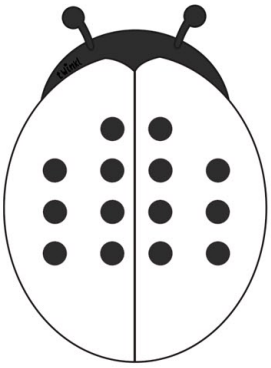

Double 7 is __

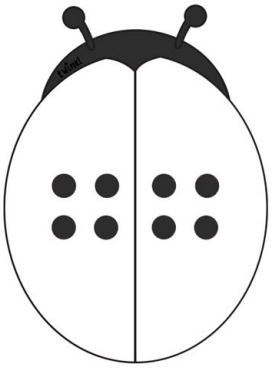

Double 4 is __

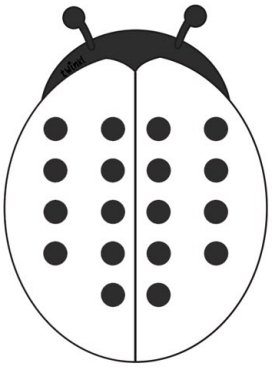

Double 9 is __

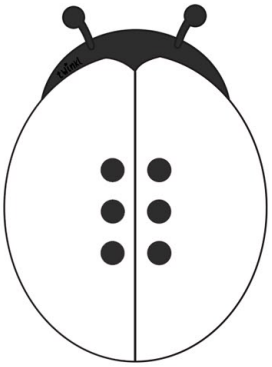

Double 3 is __

Ladybird Doubles

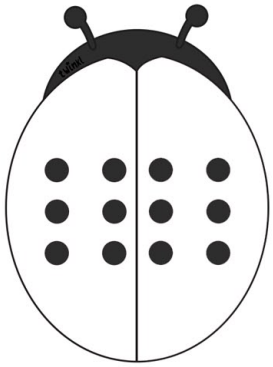

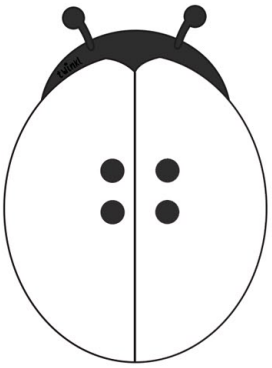

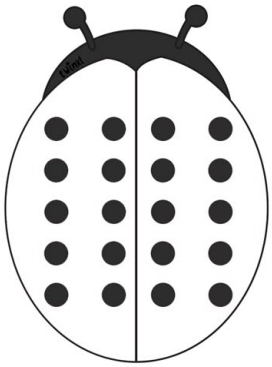

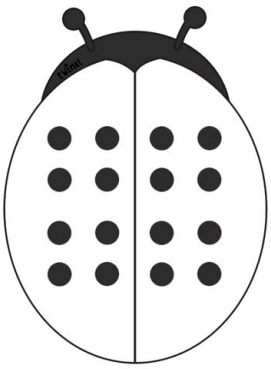

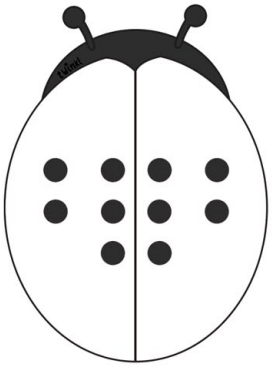

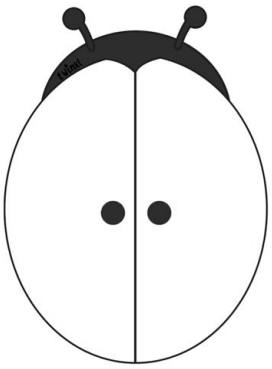

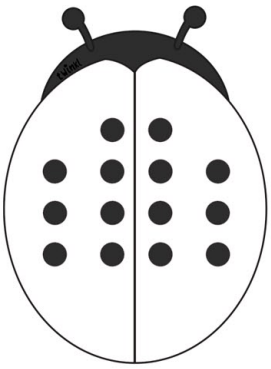

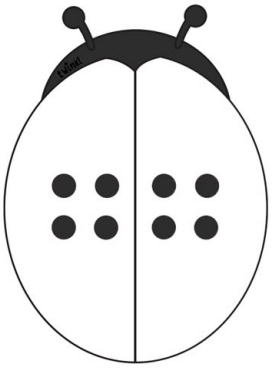

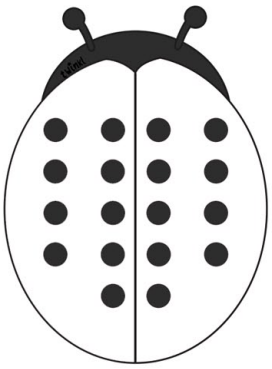

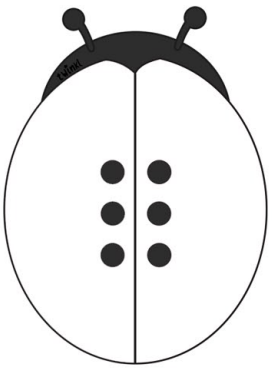

Write the number sentence for each ladybird double.