1 Are the groups equal or unequal?

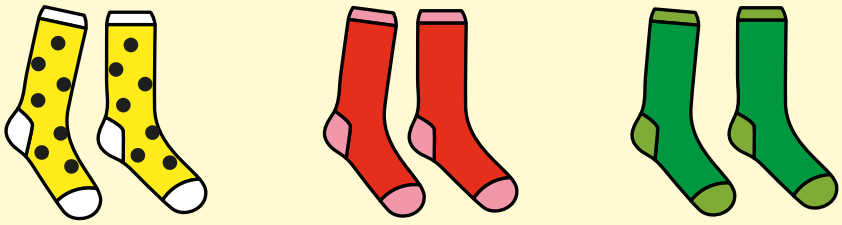

equal/unequal

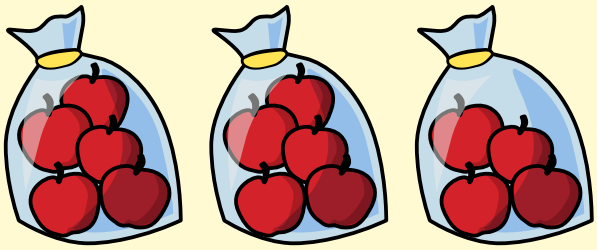

equal/unequal

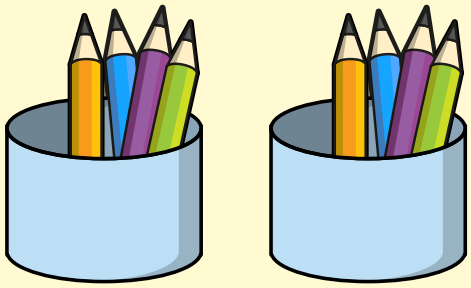

equal/unequal

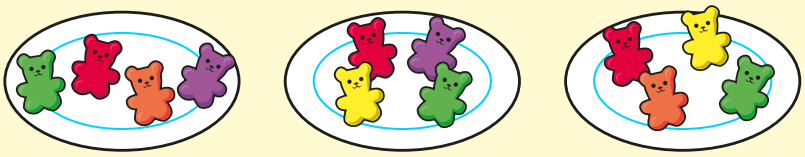

equal/unequal

© White Rose Maths 2020

2 How many fingers are there altogether?

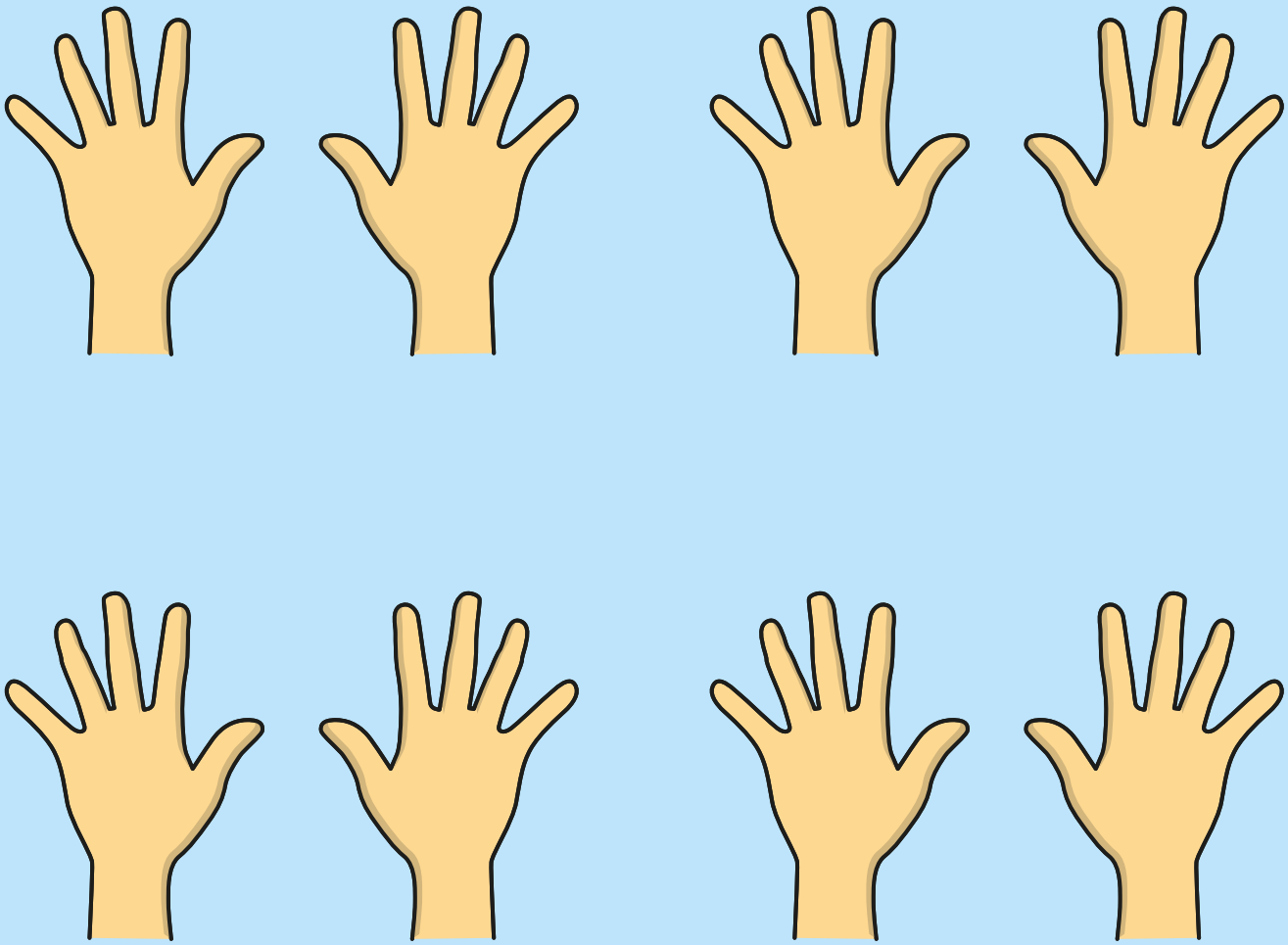

There are ☐ fingers altogether.

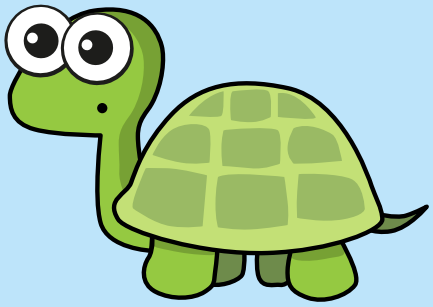

© White Rose Maths 2020

3 Ron has 6 cookies.

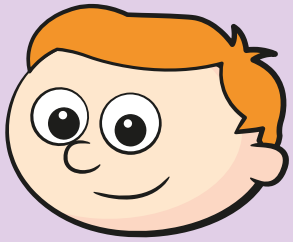

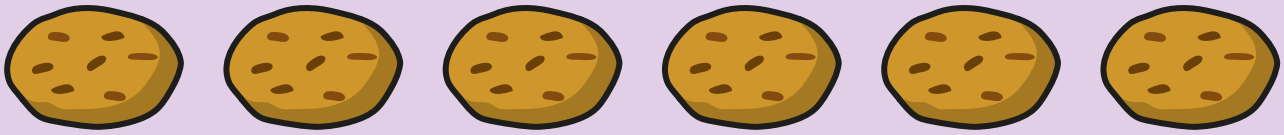

He shares them equally between 2 plates.

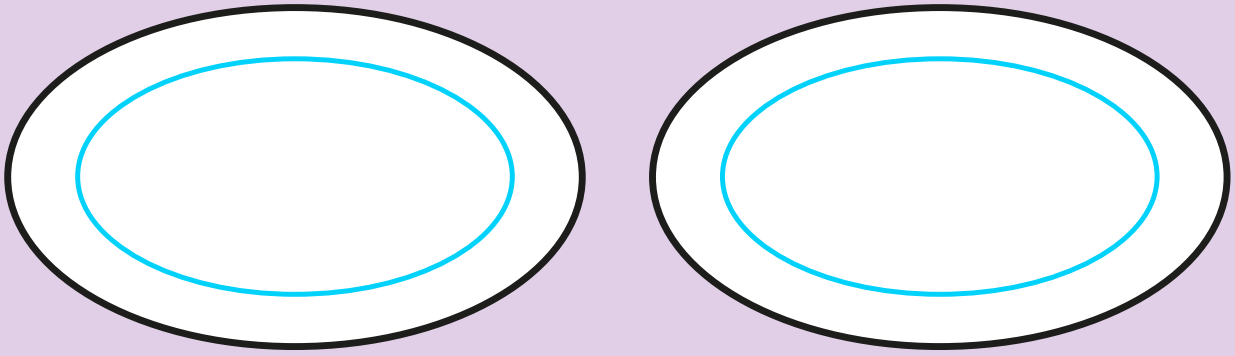

How many cookies will there be on each plate?

There will be ☐ cookies on each plate.

© White Rose Maths 2020

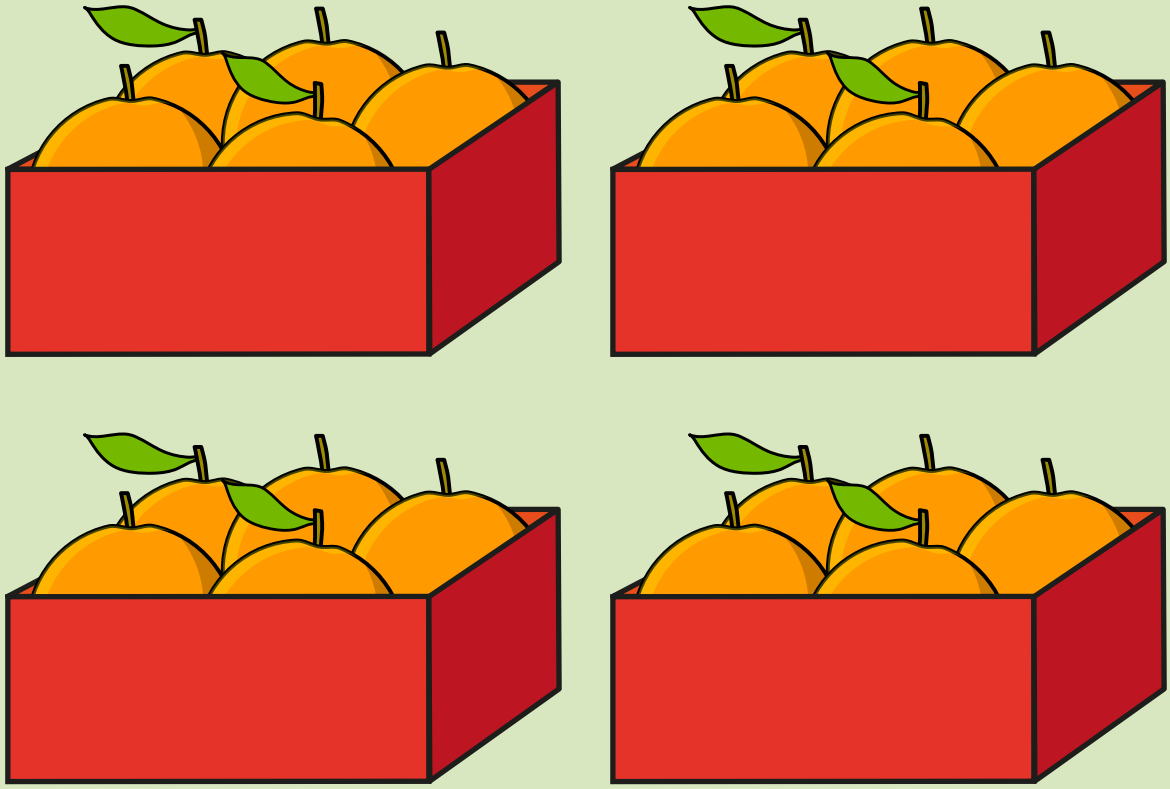

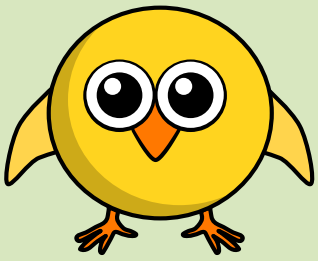

4 Complete the sentences.

There are ☐ oranges in each box.

There are ☐ boxes of ☐ oranges.

There are ☐ oranges altogether.

© White Rose Maths 2020

5

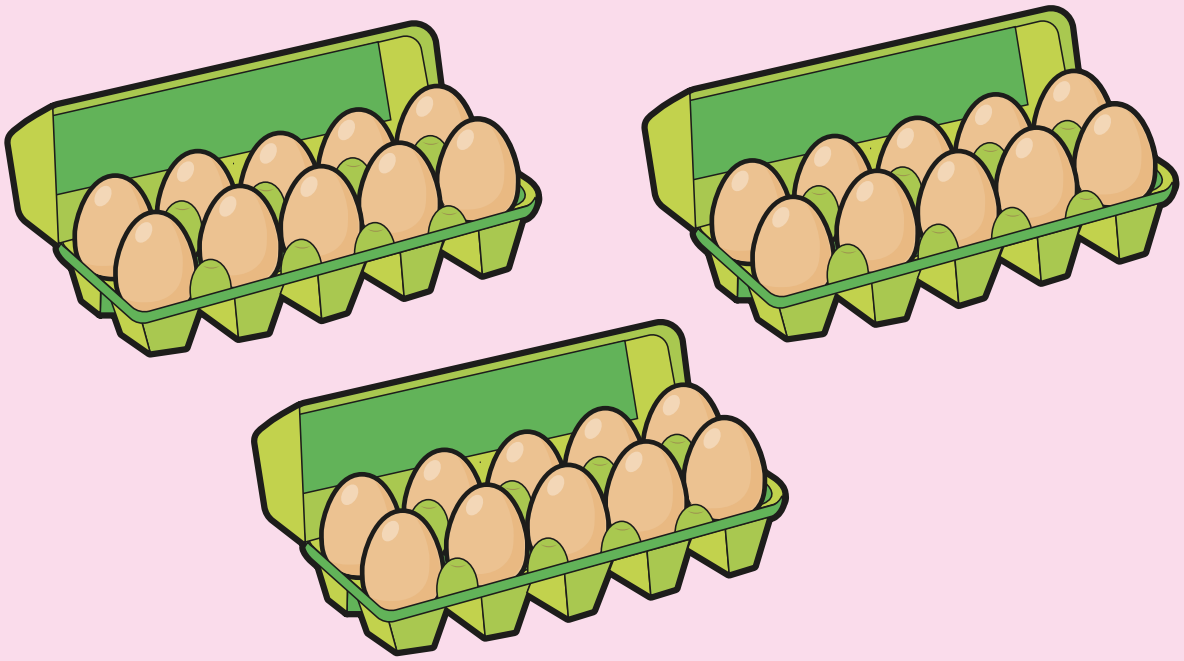

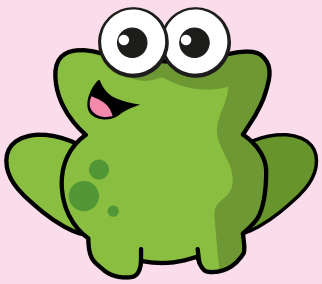

How many eggs are there altogether?
Complete the sentences.

There are ☐ eggs in each box.

There are ☐ boxes of ☐ eggs.

There are ☐ eggs altogether.

© White Rose Maths 2020